Maths

Level Two

Task Four

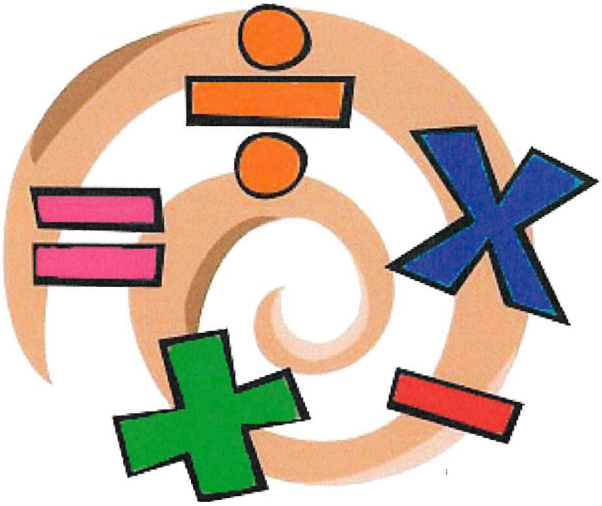

Digital and Analogue Clocks

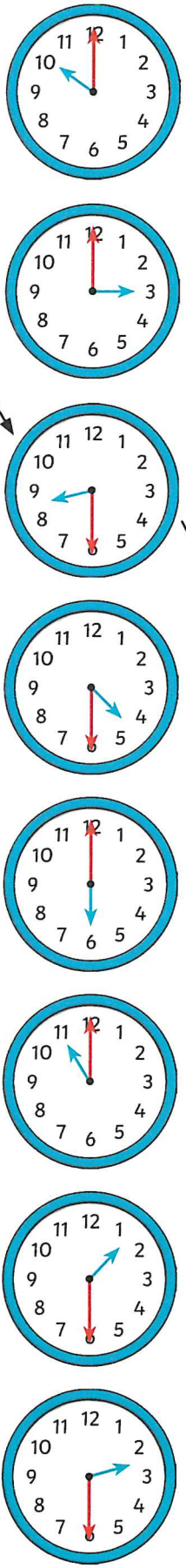

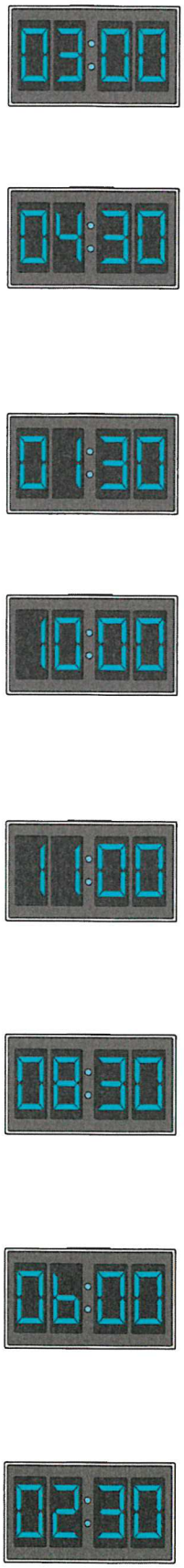

Match the different ways of representing the same time.

Half past eight

Half past one

Three o'clock

Eleven o'clock

Half past two

Half past four

Ten o'clock

Six o'clock

visit twinkl.com

Drawing the Times: Quarter Past

Draw the time on each clock.

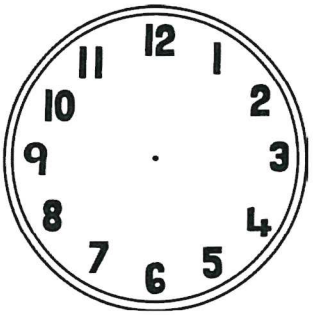

quarter past 9

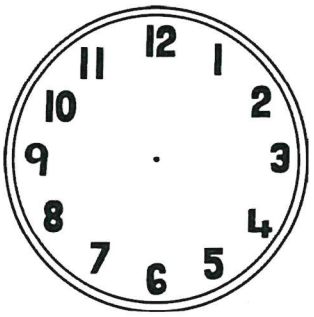

quarter past 3

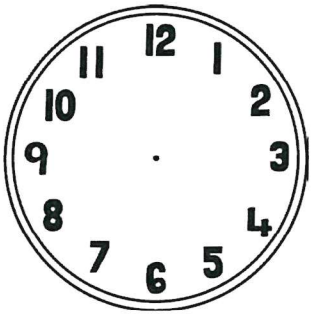

quarter past 5

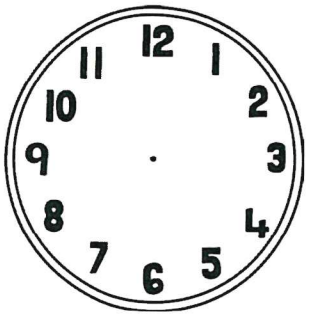

quarter past 1

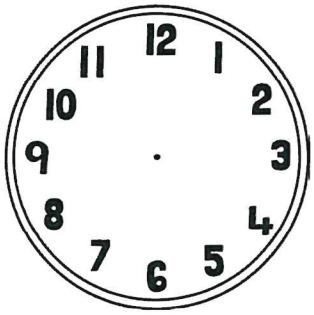

quarter past 7

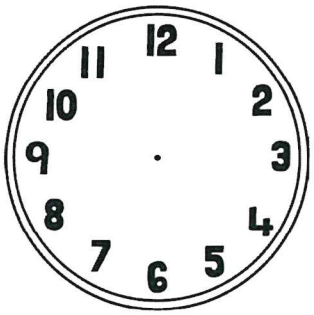

quarter past 8

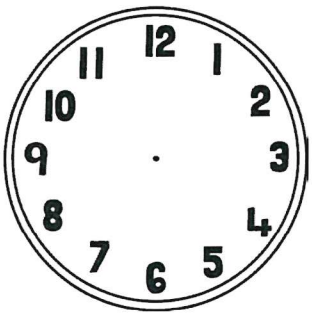

quarter past 10

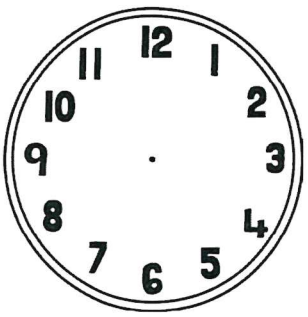

quarter past 12

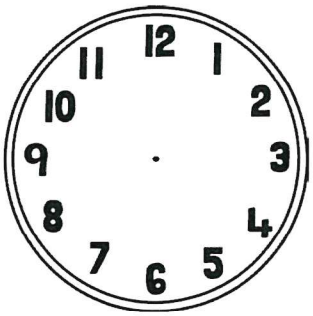

quarter past 11

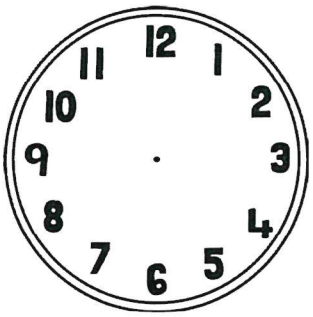

quarter past 4

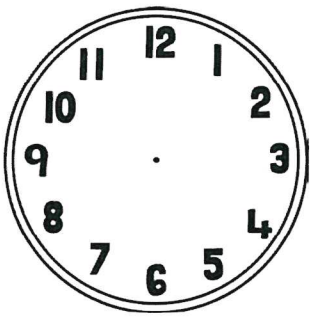

quarter past 6

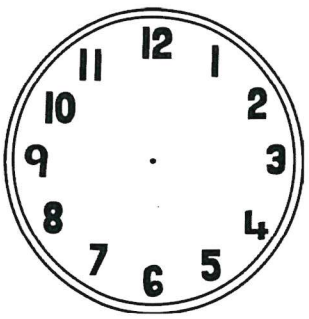

quarter past 2

Drawing the Times: Quarter Past and Quarter To

Draw the time on each clock.

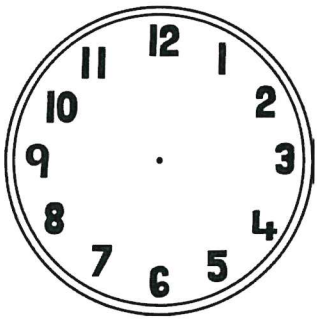

quarter past 9

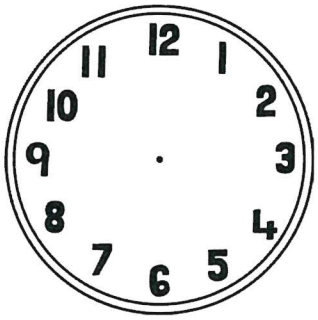

quarter past 3

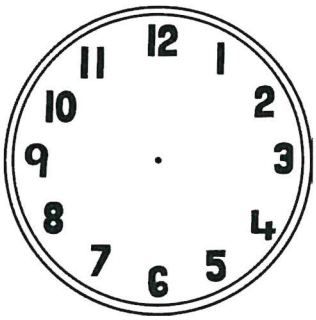

quarter to 5

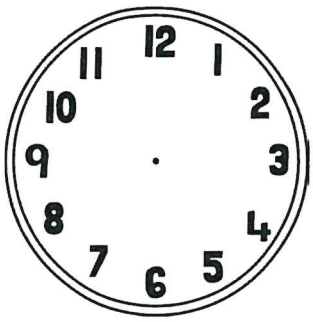

quarter past 2

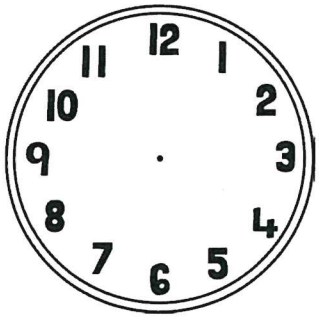

quarter past 7

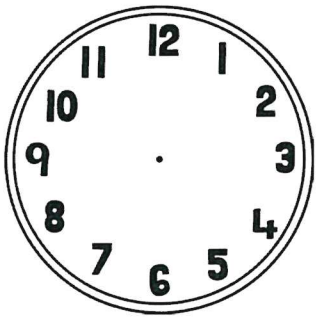

quarter to 8

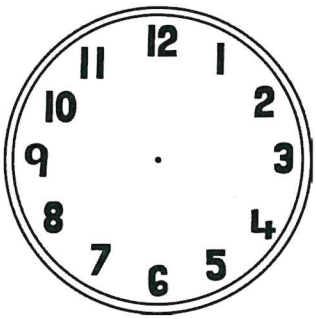

quarter past 10

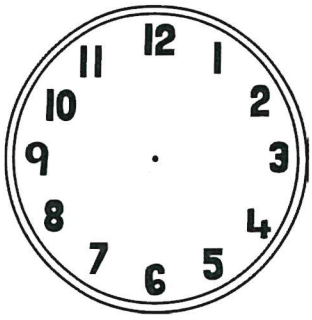

quarter to 12

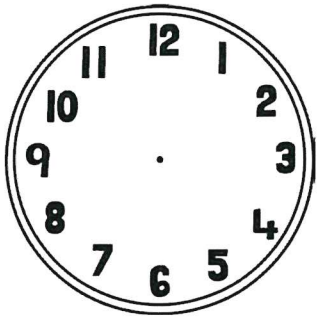

quarter past 4

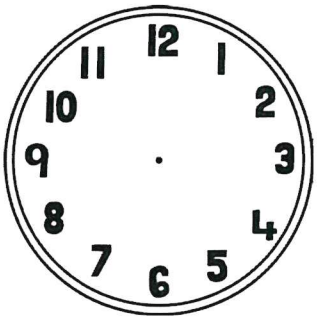

quarter past 11

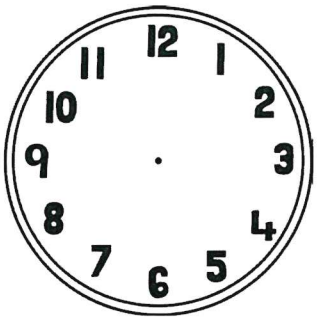

quarter to 6

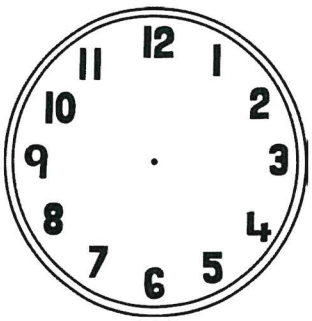

quarter to 1

Drawing the Times: Quarter To

Draw the time on each clock.

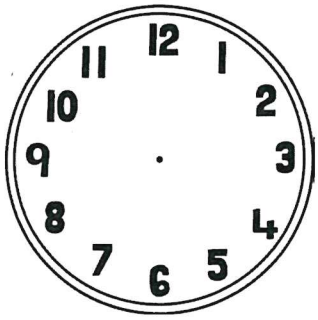

quarter to 9

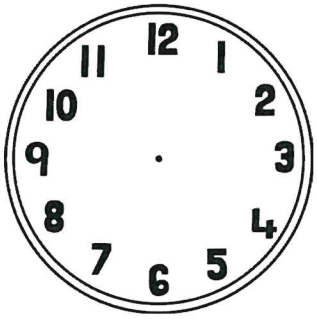

quarter to 3

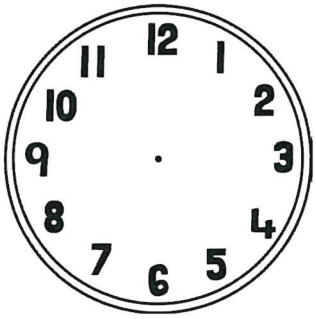

quarter to 5

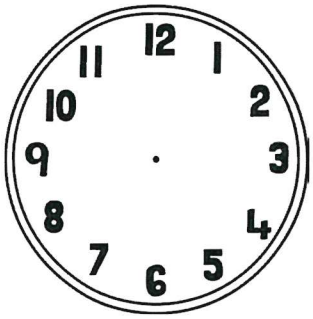

quarter to 1

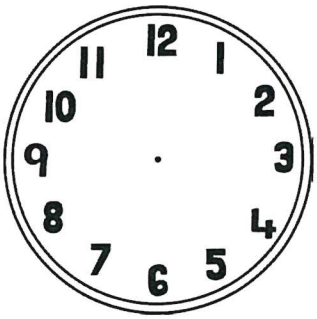

quarter to 7

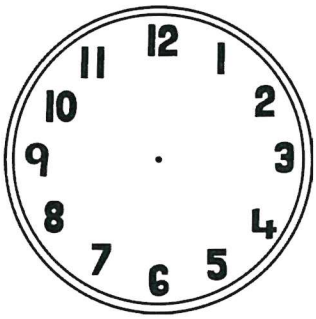

quarter to 8

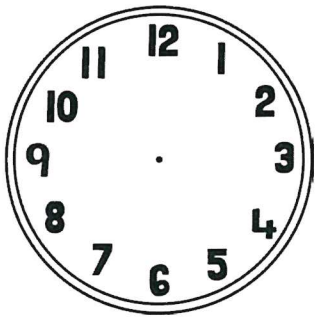

quarter to 10

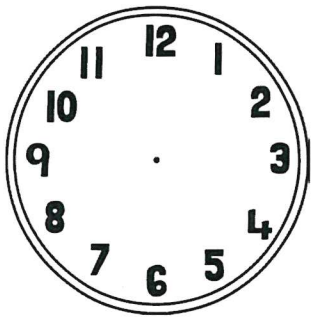

quarter to 12

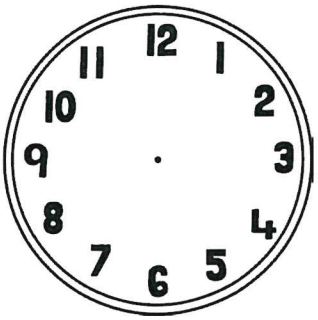

quarter to 11

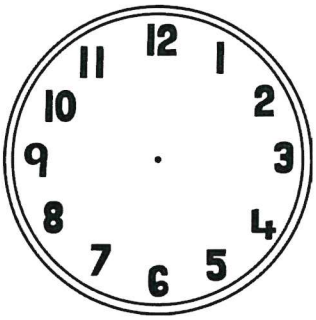

quarter to 4

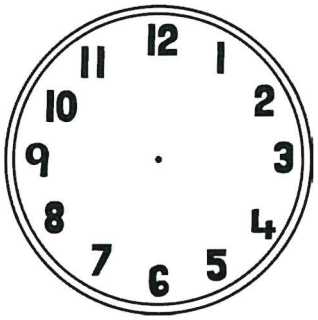

quarter to 6

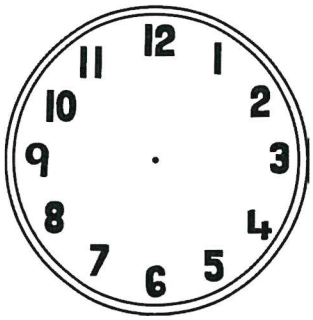

quarter to 2

Drawing the Times: Quarter To

Draw the time on each clock.

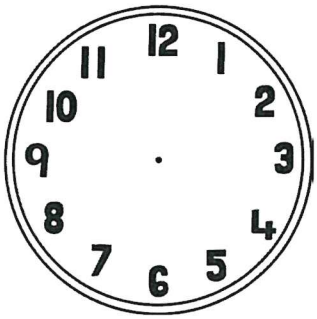

quarter to 9

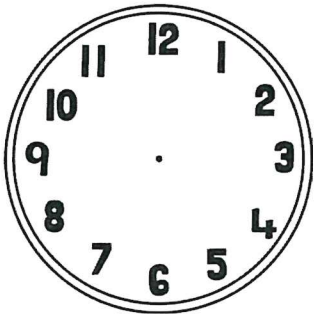

quarter to 3

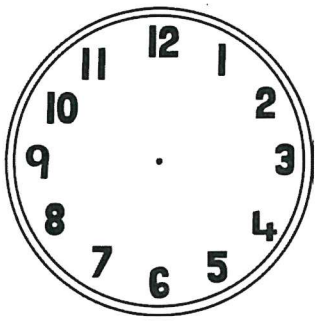

quarter to 5

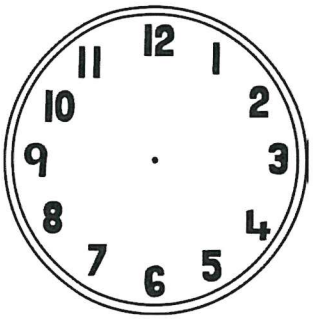

quarter to 1

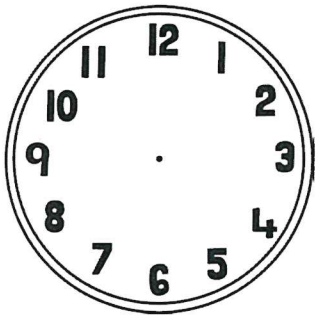

quarter to 7

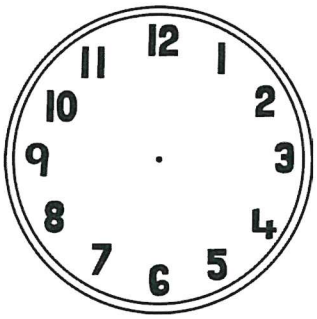

quarter to 8

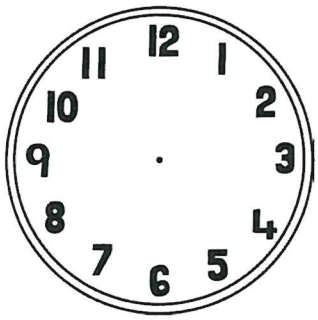

quarter to 10

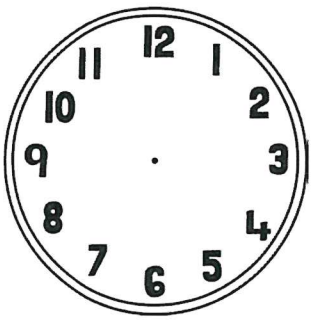

quarter to 12

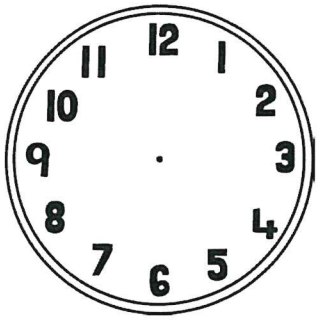

quarter to 11

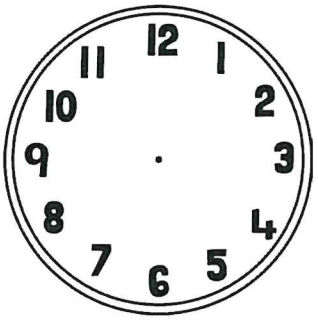

quarter to 4

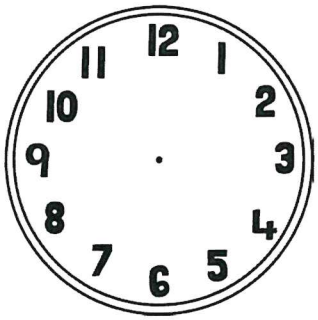

quarter to 6

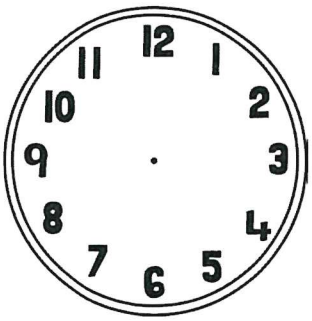

quarter to 2

Tell the Time: Writing the Time

Write the time shown on each clock.

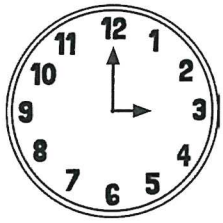

_____

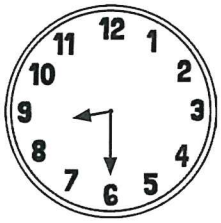

_____

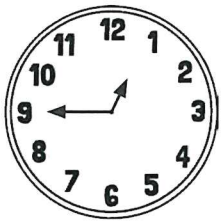

_____

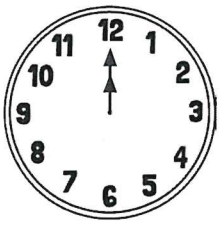

_____

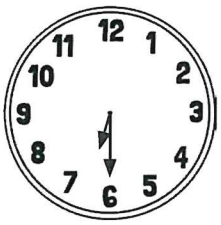

_____

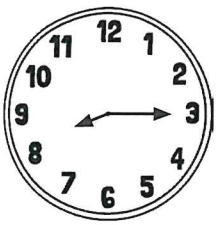

_____

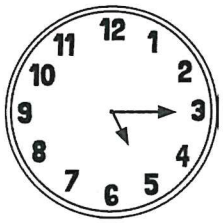

_____

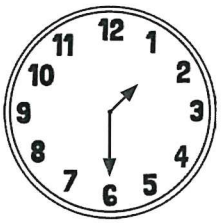

_____

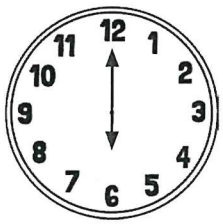

_____

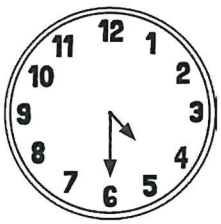

_____

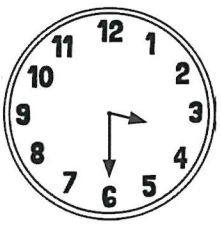

_____

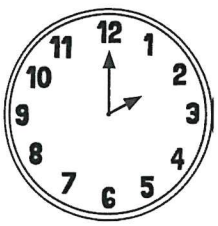

_____

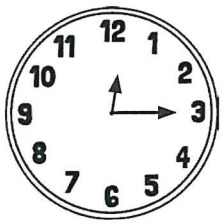

_____

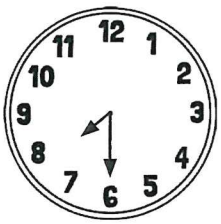

_____

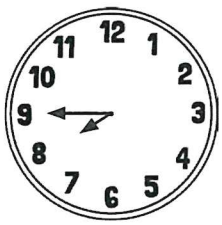

_____

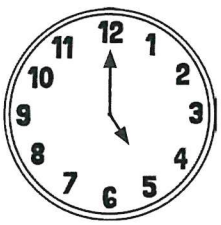

_____

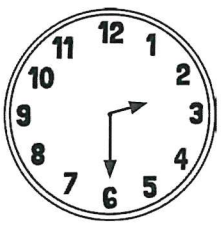

_____

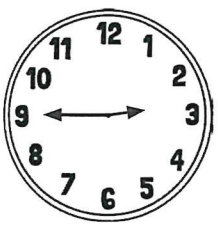

_____

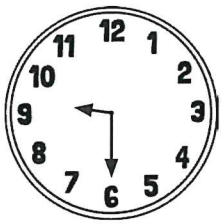

_____

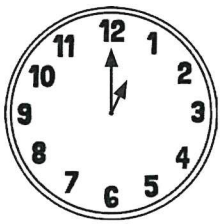

_____

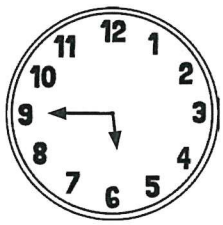

_____

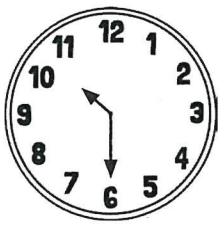

_____

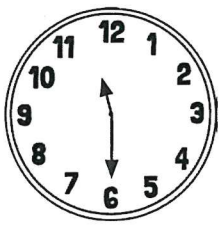

_____

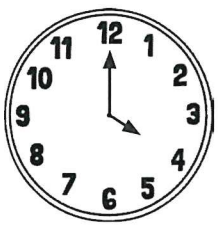

_____

visit twinkl.com

English

Level Two

Task Four

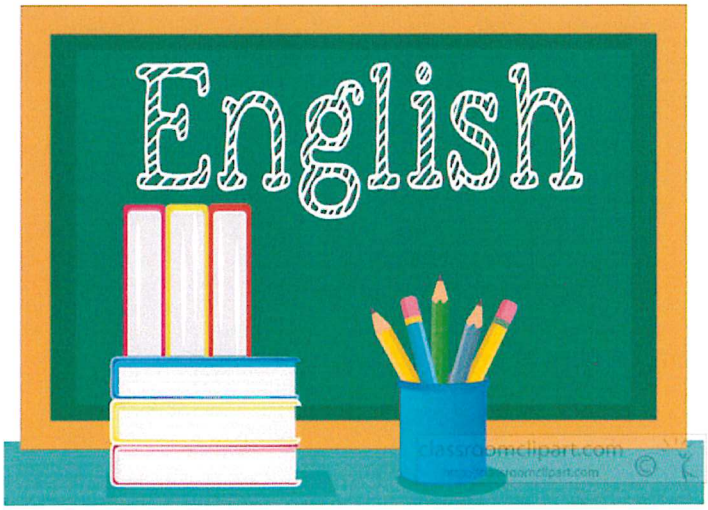

UNIT 4

Expla

Finding Information

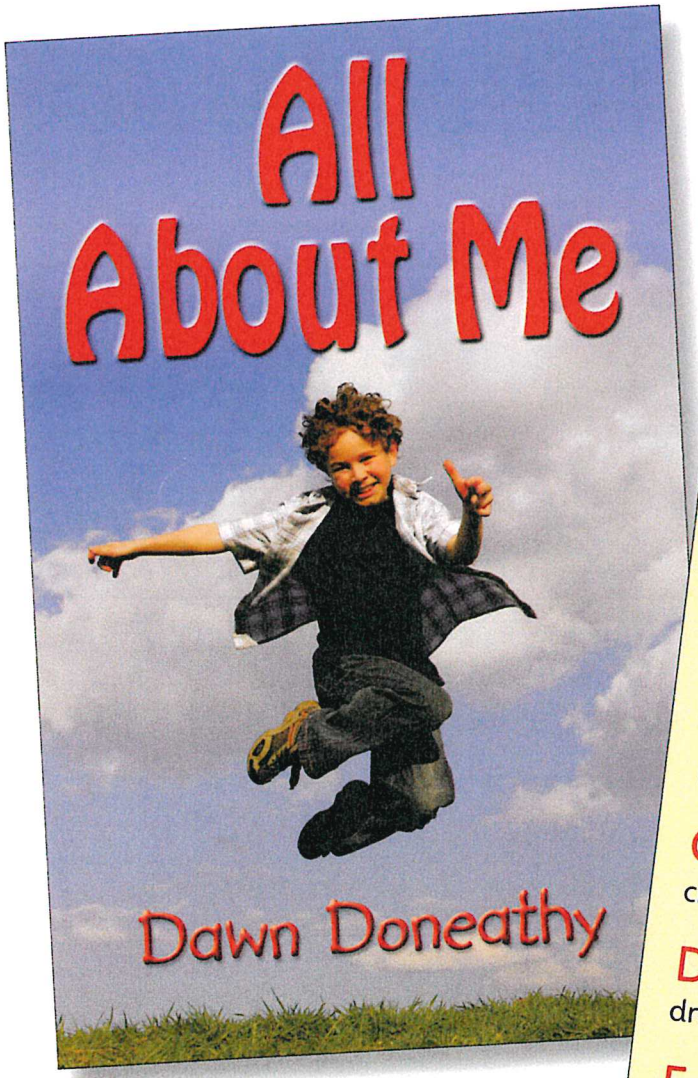

Index

B
blinking 18
bones 4, 8–9
brain 4, 7, 20–21
burping 25

C
cramp 13

D
dreaming 27

E
ears 6, 12

H
hair 5, 10
heart 4, 16–17
hiccups 25

M
mouth

N
nose

S
skin
sleeping

T
tears
teeth

W
windpipe 14,

T V Teach

Look at the front cover.

1 What is the book about?

2 Who wrote the book?

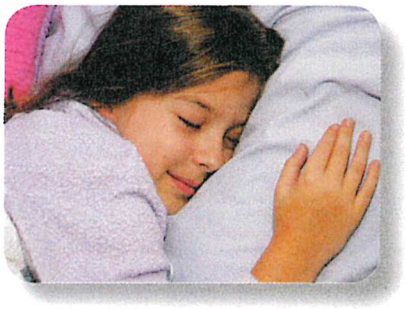

Look at the index.

3 What is an index used for?

4 On what pages would you find information on the heart?

5 On what page would you find information on teeth?

6 **Nouns** are naming words.

List five nouns found in the index.

7 Sleeping can be found on page 27.

What else can be found on this page? Why?

8 On which page do you think there would be information on 'Why do I blink'?

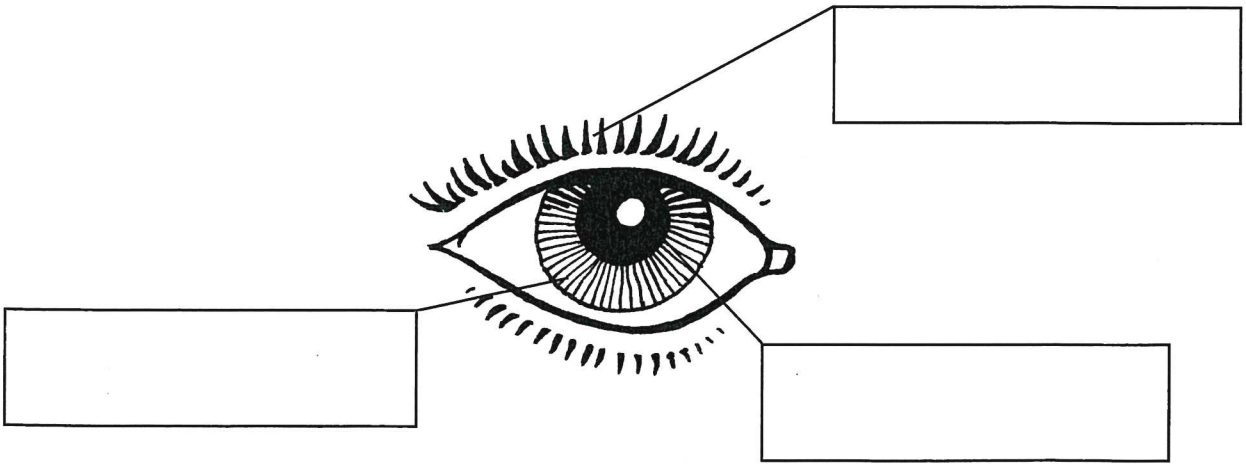

9 Look up information on eyes.

Can you fill in these missing labels?